DİKDÖRTGEN VE ÖZELLİKLERİ

- Karşılıklı kenarları .....
- Karşılıklı kenarlarının uzunlukları .....
- Açıları .....
- Köşegen uzunlukları .....

İMT Hoca

KARE VE ÖZELLİKLERİ

- Karşılıklı kenarları .....
- Bütün kenarlarının uzunlukları .....
- Açıları .....
- Köşegen uzunlukları .....

PARALELKENAR VE ÖZELLİKLERİ

- Karşılıklı kenarları .....
- Karşılıklı kenar uzunlukları .....
- Karşılıklı açılarının ölçüleri .....

İMT Hoca

EŞKENAR DÖRTGEN VE ÖZELLİKLERİ

- Karşılıklı kenarları .....
- Bütün kenarlarının uzunlukları .....
- Karşılıklı açılarının ölçüleri .....

YAMUK VE ÖZELLİKLERİ

En az bir çift ..... kenarı vardır.

İMT Hoca

PEKİŞTİRELİM

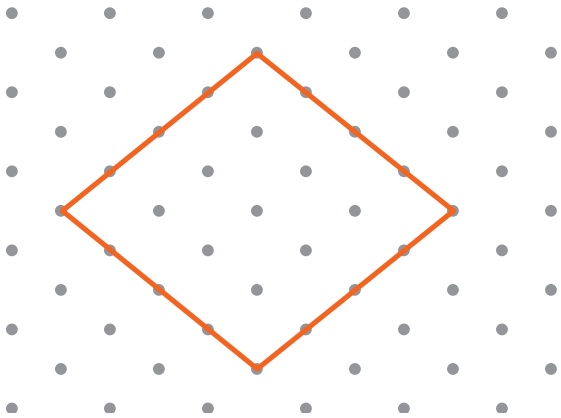

İzometrik kâğıtta verilen dörtgen için hangisi söylenemez?

A) Paralelkenar

B) Eşkenar dörtgen

C) Köşegenleri eşit uzunluktadır.

D) Köşegenler dik kesişir.

HEPSİ BİR ARADA

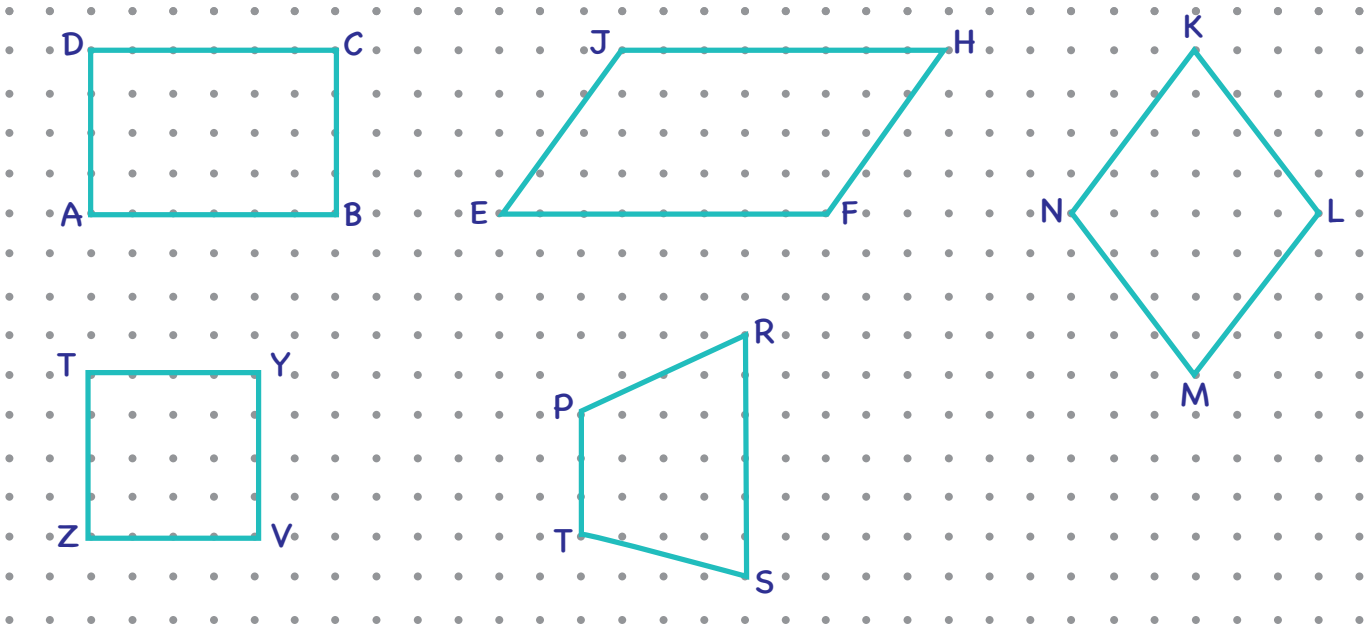

İMT Hoca